First Grade ESSENTIALS

for Social Studies

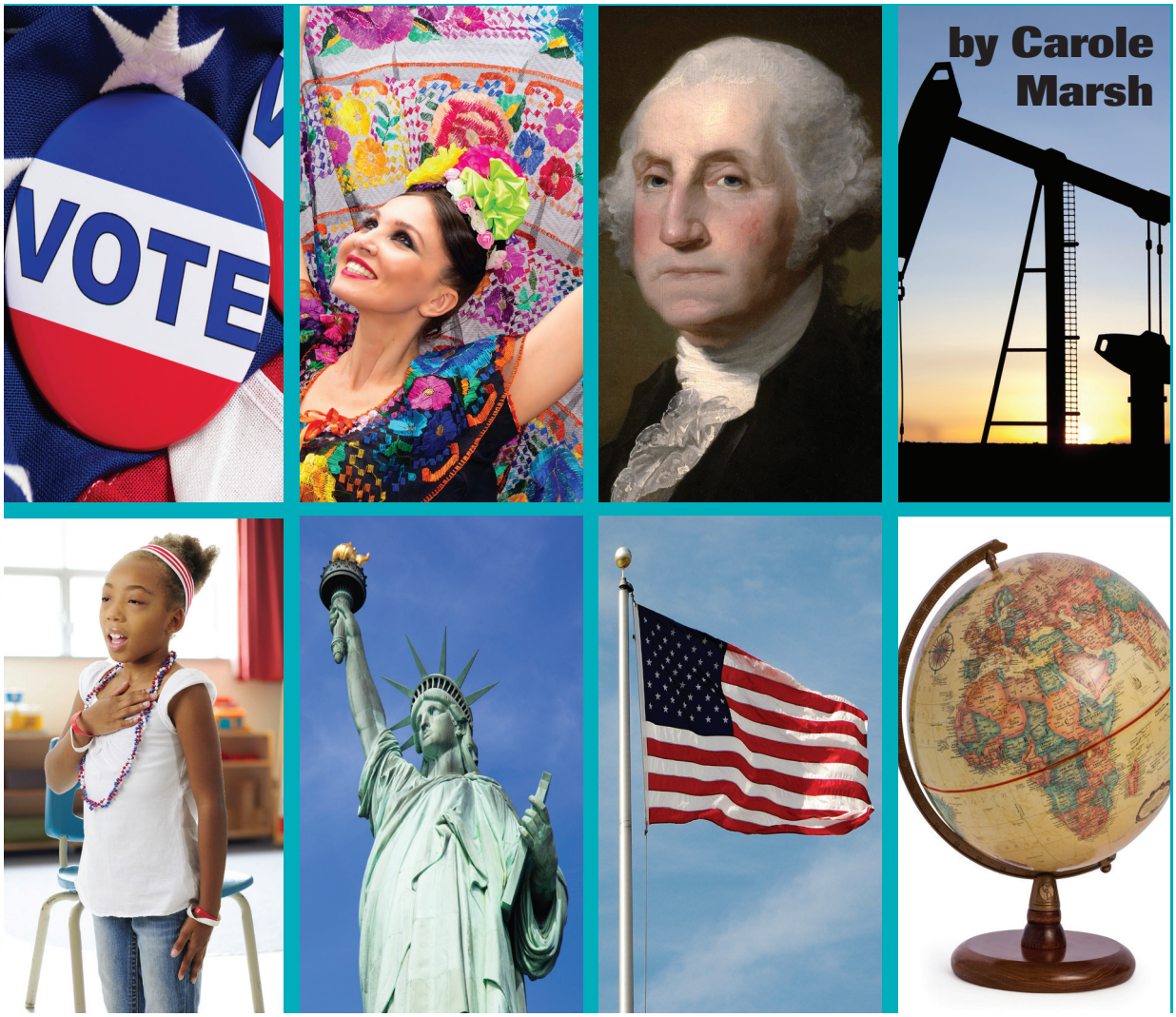

by Carole Marsh

REPRODUCIBLE!

Months of the Year

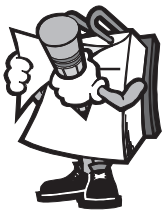

There are 12 **months** in a year. They are:

1 January	2 February	3 March	4 April
5 May	6 June	7 July	8 August
9 September	10 October	11 November	12 December

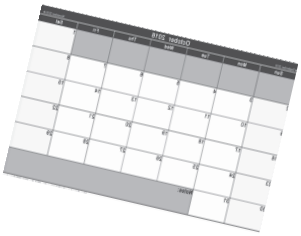

Use a calendar to study the months of the year.
Answer these questions.

1. What month is the first month of the year?

   _____

2. How many months are in a year?

   _____

3. What month comes between June and August?

   _____

4. Fill in the blank: March, _____, May

5. What is the last month of the year?

   _____

Shapes of Places

Maps show the **shapes** of places. You can find things on a map by looking at their shapes. All the states have unique shapes. Individual states and the United States can be found by their shapes on maps and globes.

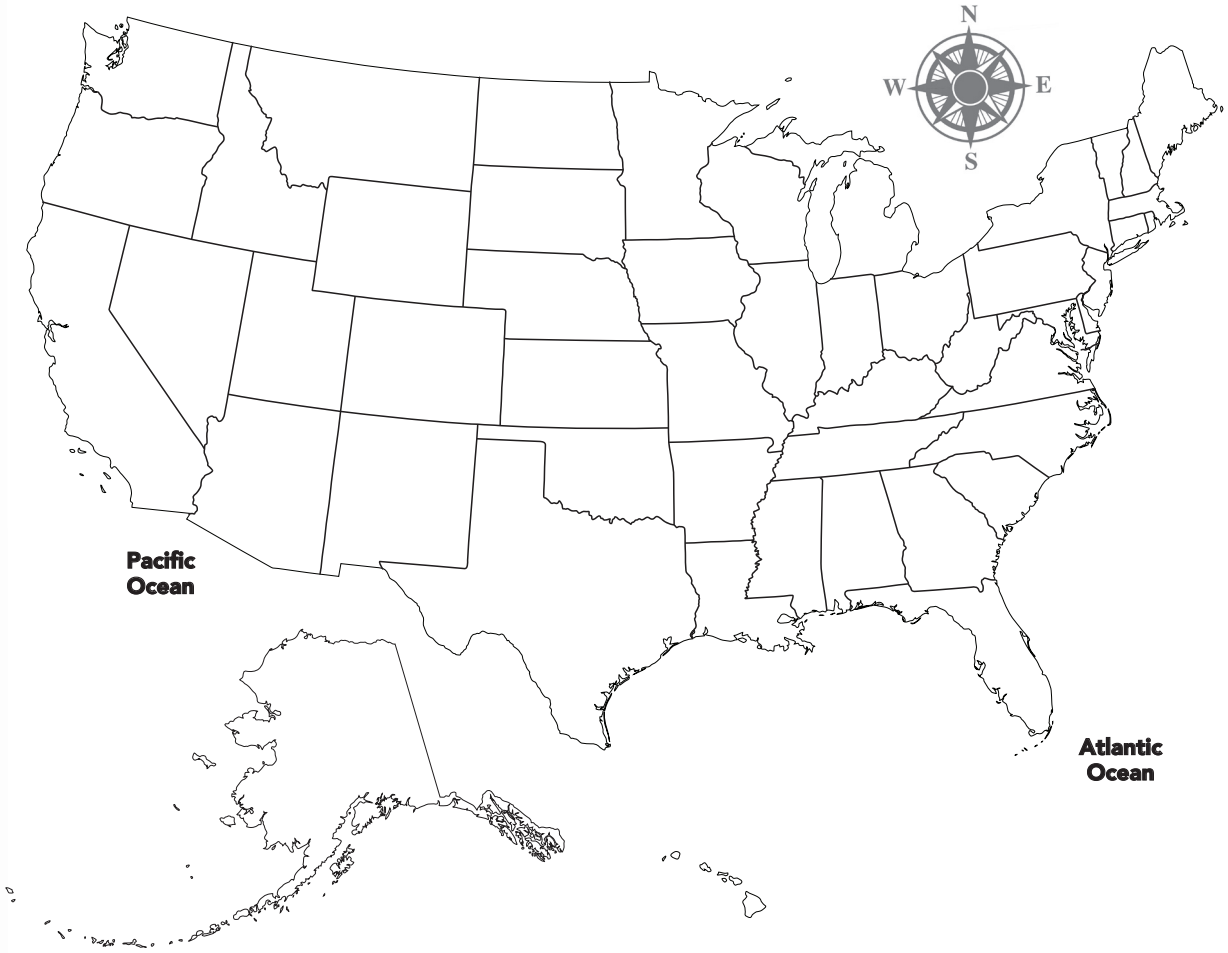

This map shows the shape of the United States of America.
Trace the United States in blue.

Find your state in the United States.
Color your state red. Color the rest of the United States yellow.

American Flag

The **American flag** is a patriotic symbol of the United States. It represents our country.

Americans often display the flag outside on flagpoles, homes, and buildings.

When we display and salute the American flag, we show we are proud to be Americans!

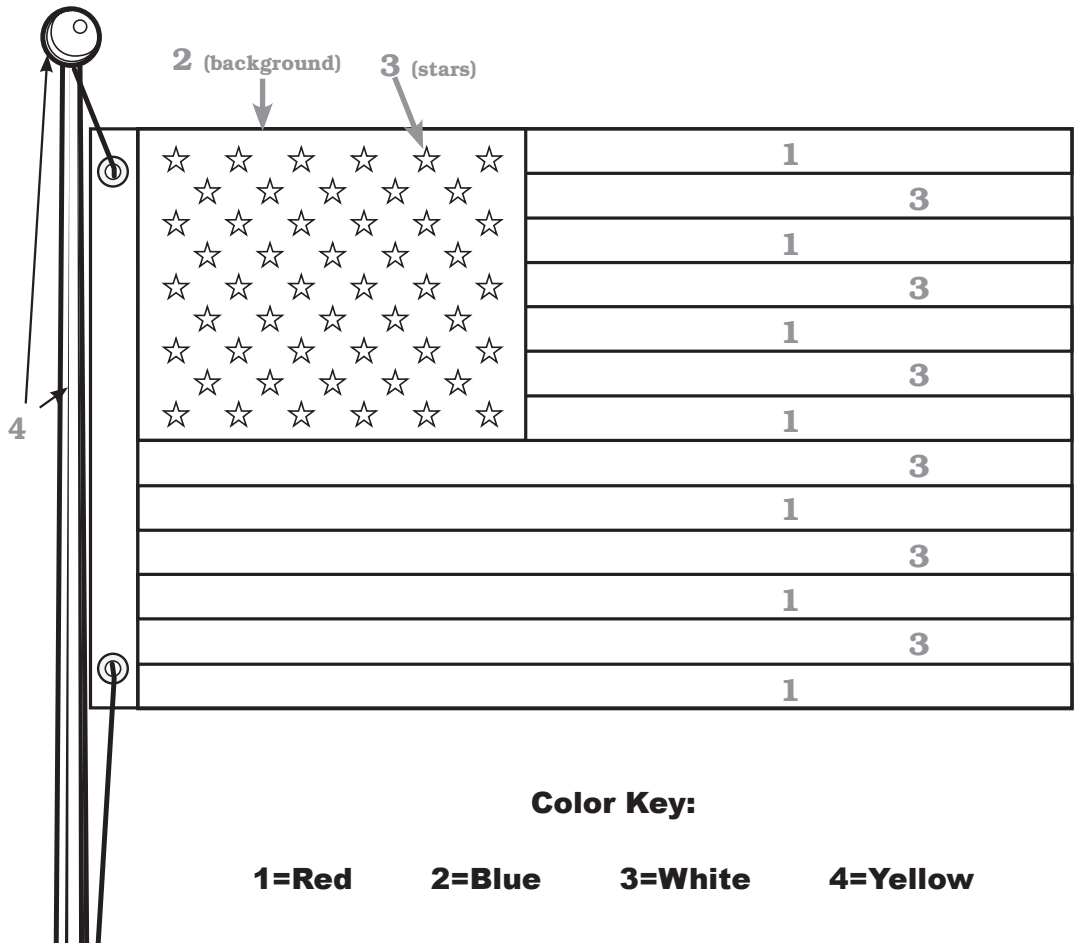

Color the flag using the color key.

Color Key:

1=Red **2=Blue** **3=White** **4=Yellow**

The Statue of Liberty

The **Statue of Liberty** is an American monument.
It is located in New York City.

The Statue of Liberty was given to America by France in 1886.
It was given as a sign of friendship. Today, the statue is a
symbol of freedom for the whole world!

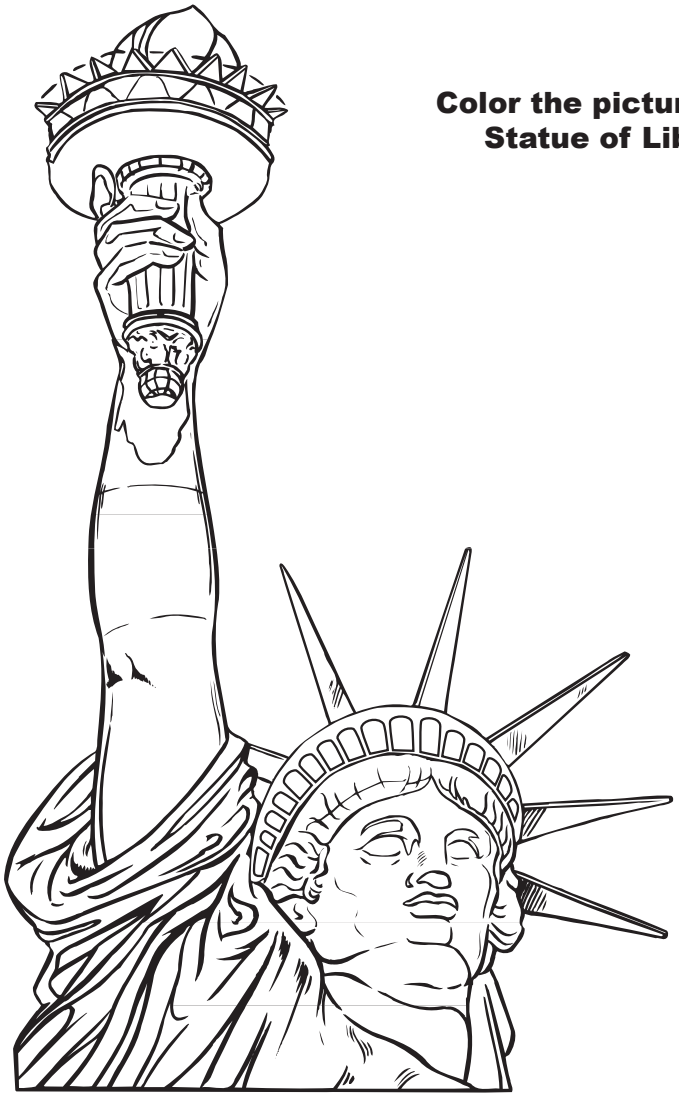

Color the picture of the Statue of Liberty.

What does the Statue of Liberty symbolize? _____